AFC BOURNEMOUTH

COMMUNITY SPORTS TRUST

ACTIVITY BOOK

NAME

VOL.5

COMMUNITY SPORTS TRUST SUPPORTED BY Vitality

Premier League

FOOTBALL GEOGRAPHY

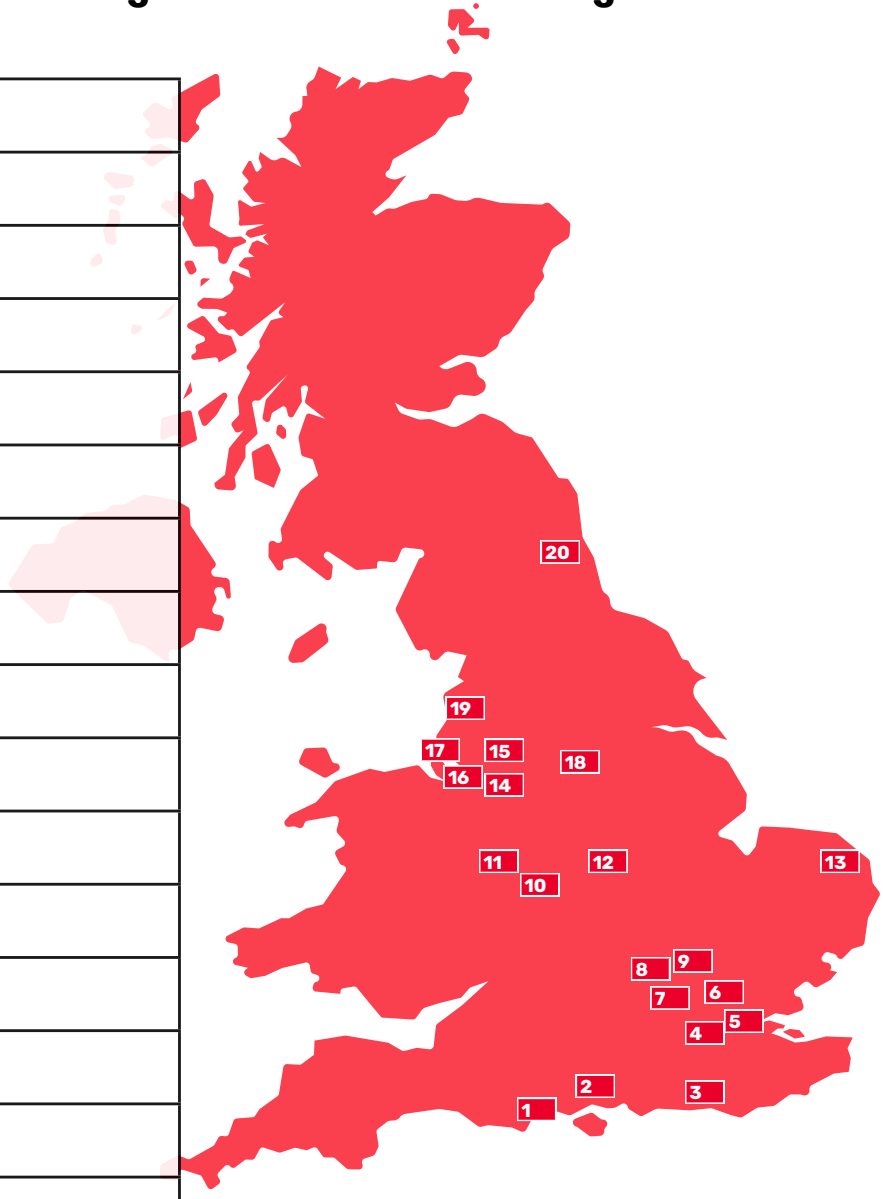

Can you allocate the Premier League football team to the right number

1	
2	
3	
4	
5	
6	
7	
8	
9	
10	
11	
12	
13	
14	
15	
16	
17	
18	
19	
20	

Answers

1- AFC Bournemouth
2- Southampton
3-Brighton
4-Crystal Palace
5-West Ham United
6- Arsenal
7- Chelsea
8- Watford
9- Tottenham
10- Aston Villa
11- Wolves
12- Leicester
13- Norwich
14- Man City
15- Man Utd
16- Liverpool
17- Everton
18 Sheffield Utd
19 Burnley
20 Newcastle Utd

THE SQUADS

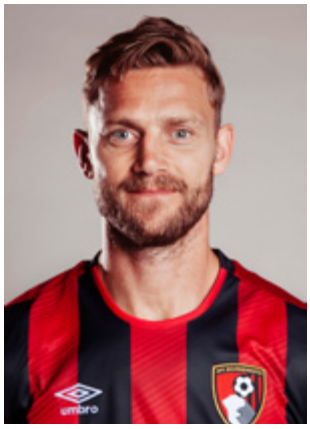

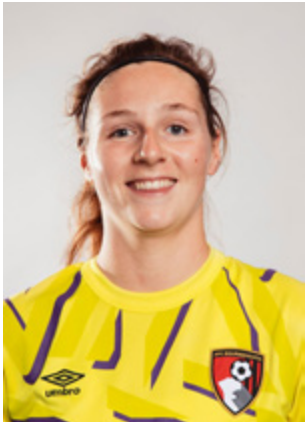

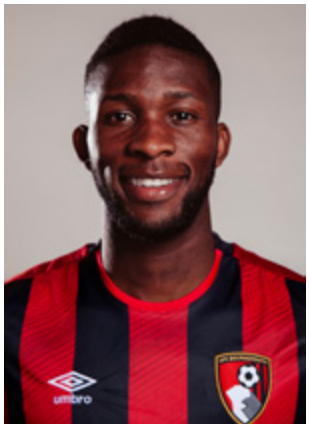

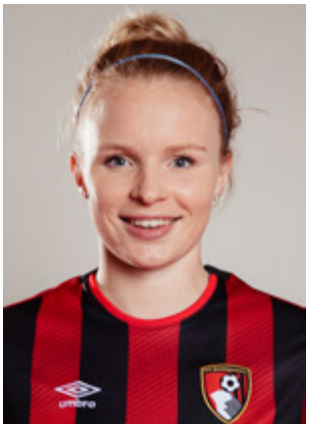

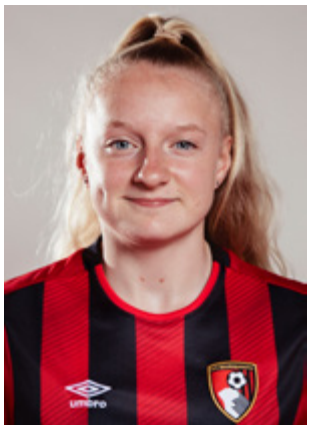

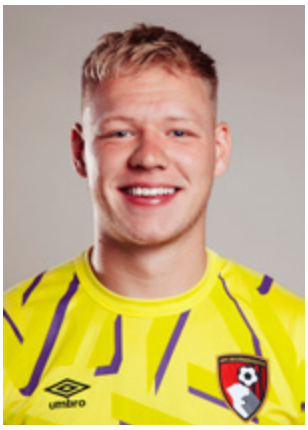

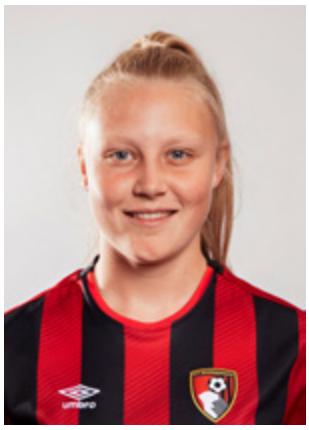

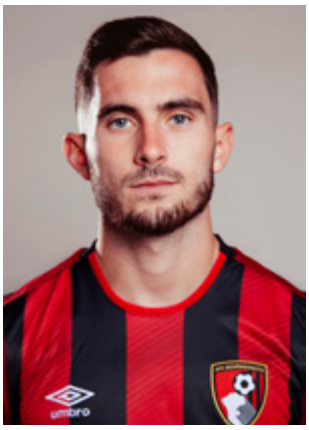

Can you find out how many of the players below play in each position?

You can use the AFC Bournemouth website to help you.

How many goalkeepers can you see?

How many defenders can you see?

How many midfielders can you see?

How many forwards can you see?

GET TO TRAINING ON TIME

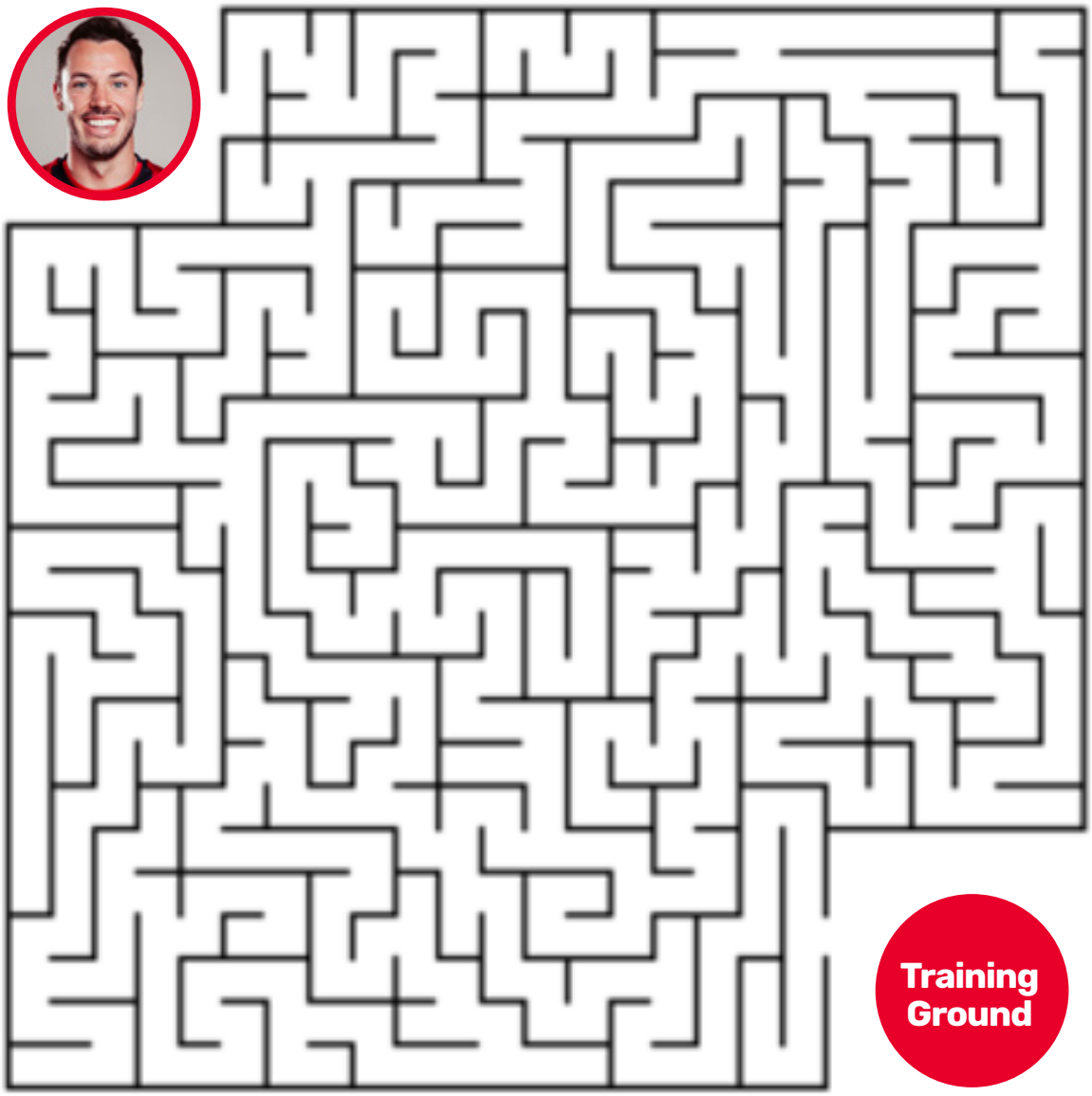

Time yourself to see if you can complete the task in less than 15 minutes.

Training starts in 15 minutes and Adam Smith hasn't arrived yet.
Can you find your way through the maze to get Adam Smith to training on time?

GUESS THE PLAYER

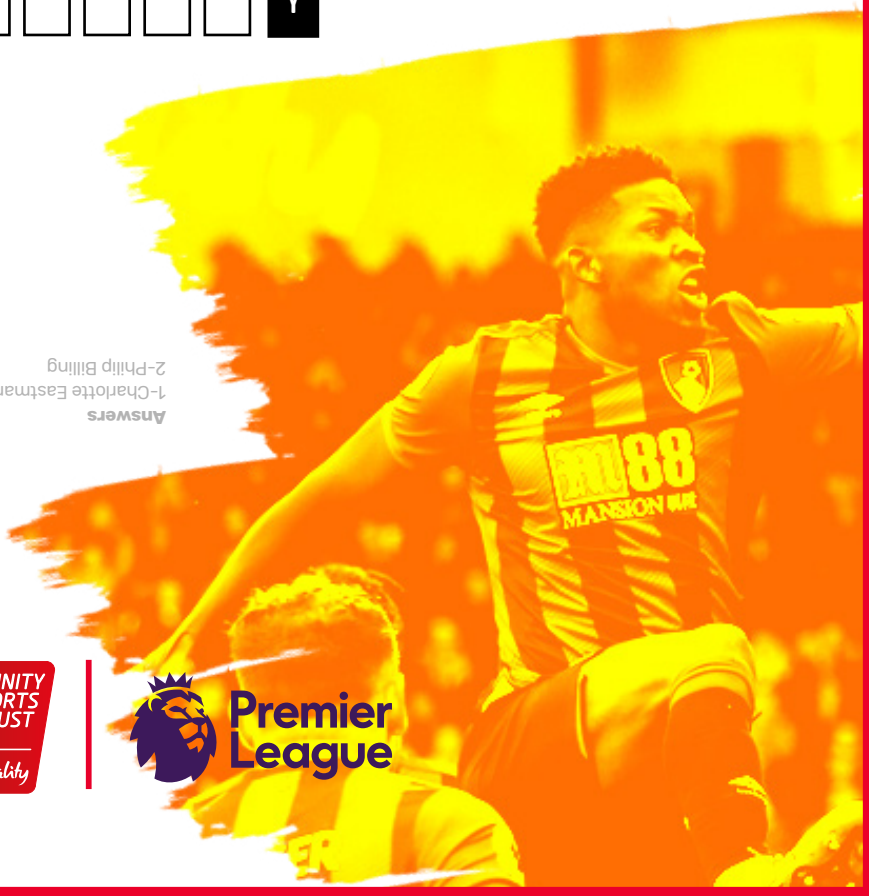

Work out the names of the men's and women's players.

You can use the website to help you

C _ _ _ _ _ _ _ _ _ _ _ _ _ _ N

P _ _ _ _ _ _ _ _ _ _ _ _ _ G

T _ _ _ _ _ _ _ _ _ _ _ Y

J _ _ _ _ _ _ _ _ _ _ N

E _ _ _ _ _ _ _ S

K _ _ _ _ _ _ _ _ R

R _ _ _ _ _ _ _ _ _ G

G _ _ _ _ _ _ _ _ _ _ Y

Answers

1-Charlotte Eastman
2-Philip Billing
3-Terri Harvey
4-Jack Simpson
5-Emma Davis
6-Kyle Taylor
7-Ruth Topping
8-Gavin Kilkenny

AFC BOURNEMOUTH COMMUNITY SPORTS TRUST SUPPORTED BY Vitality | Premier League

GOAL TALLY

Using the stats answer the questions below.

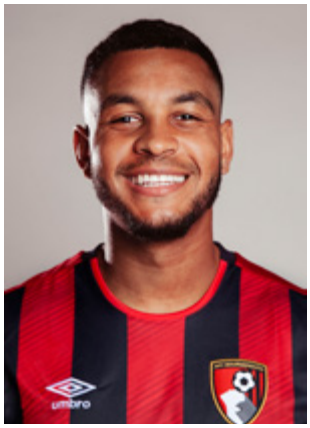

JOSHUA KING
4 GOALS

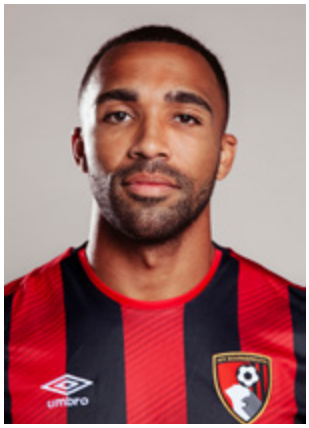

CALLUM WILSON
9 GOALS

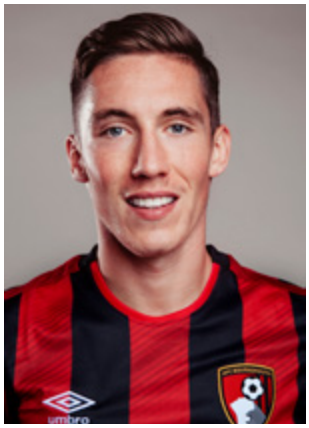

HARRY WILSON
7 GOALS

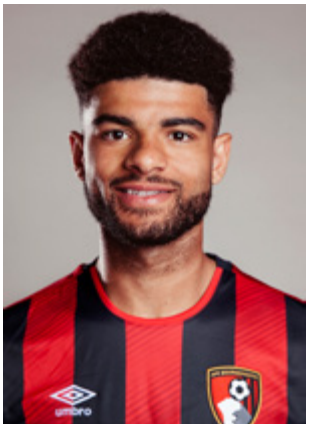

PHILIP BILLING
3 GOALS

How many goals would I have scored if I added together Harry Wilson and Joshua King's goals?

Which pair has scored more goals: Callum Wilson and Philip Billing or Joshua King and Harry Wilson?

How many goals have I scored if I multiplied Callum Wilson's goals and Joshua King's goals?

What is the total number of goals scored by all the players mentioned above?

Answers
11, Callum Wilson and Philip Billing, 36, 23

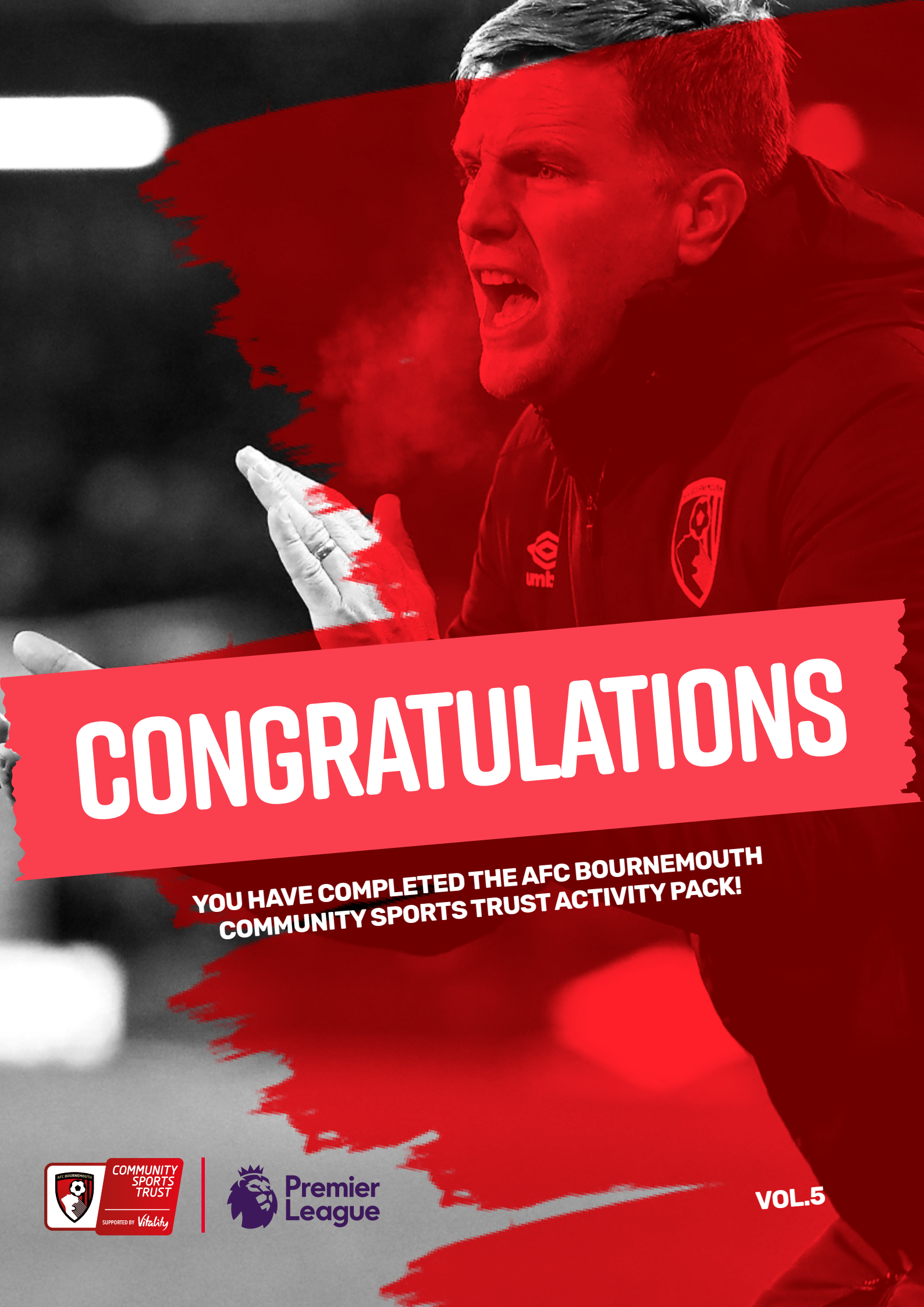
CONGRATULATIONS
YOU HAVE COMPLETED THE AFC BOURNEMOUTH COMMUNITY SPORTS TRUST ACTIVITY PACK!
COMMUNITY SPORTS TRUST
SUPPORTED BY Vitality
Premier League
VOL.5